UNIVERSITY OF CAMBRIDGE INTERNATIONAL EXAMINATIONS
General Certificate of Education Advanced Subsidiary Level and Advanced Level

GEOGRAPHY **9696/03**

Paper 3 Advanced Human Options **May/June 2009**

INSERT

1 hour 30 minutes

READ THESE INSTRUCTIONS FIRST

This Insert contains all the Figures and the Table referred to in the questions.

This document consists of **4** printed pages.

IB09 06_9696_03_INSERT/3RP
© UCLES 2009

UNIVERSITY of CAMBRIDGE
International Examinations

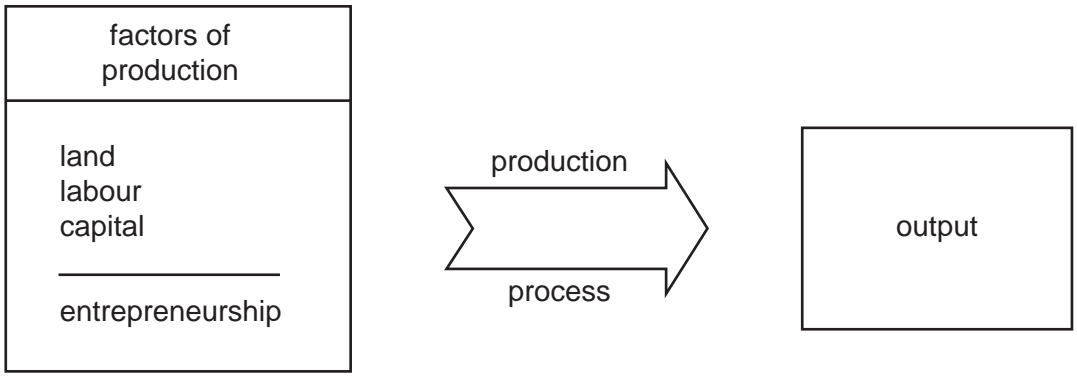

Fig. 1 for Question 2

The factors of production

© UCLES 2009

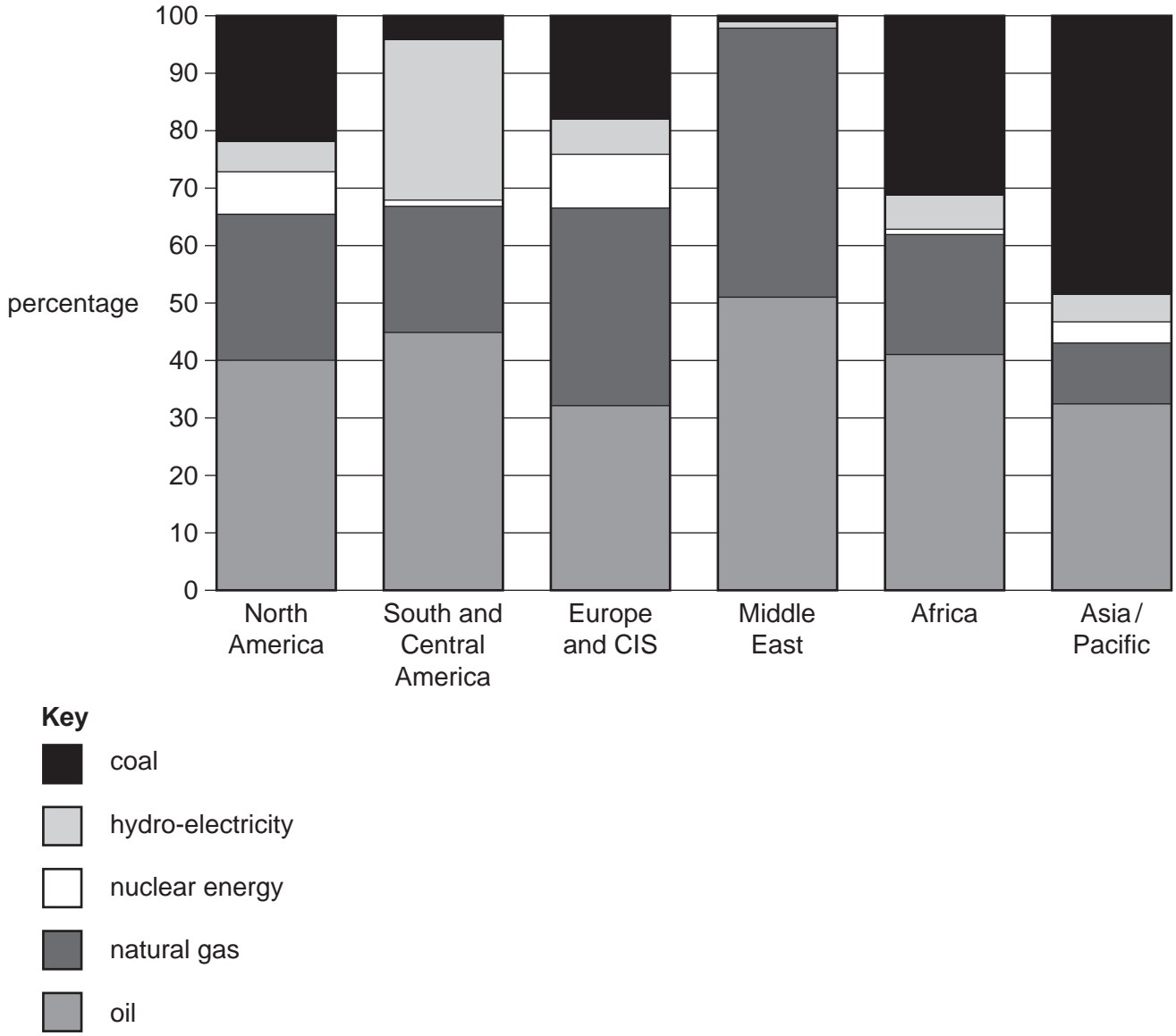

Fig. 2 for Question 3

Energy consumption from different sources for world regions, 2006

Table 1 for Question 6

International tourist arrivals

	international tourist arrivals (millions)			
	actual		forecast	
world region	**1995**	**2000**	**2010**	**2020**
Europe	335	390	527	717
East Asia / Pacific	80	116	231	438
Americas	110	134	195	284
Africa	20	27	46	75
Middle East	14	19	37	69
South Asia	4	6	11	19
total	*563*	*692*	*1047*	*1602*

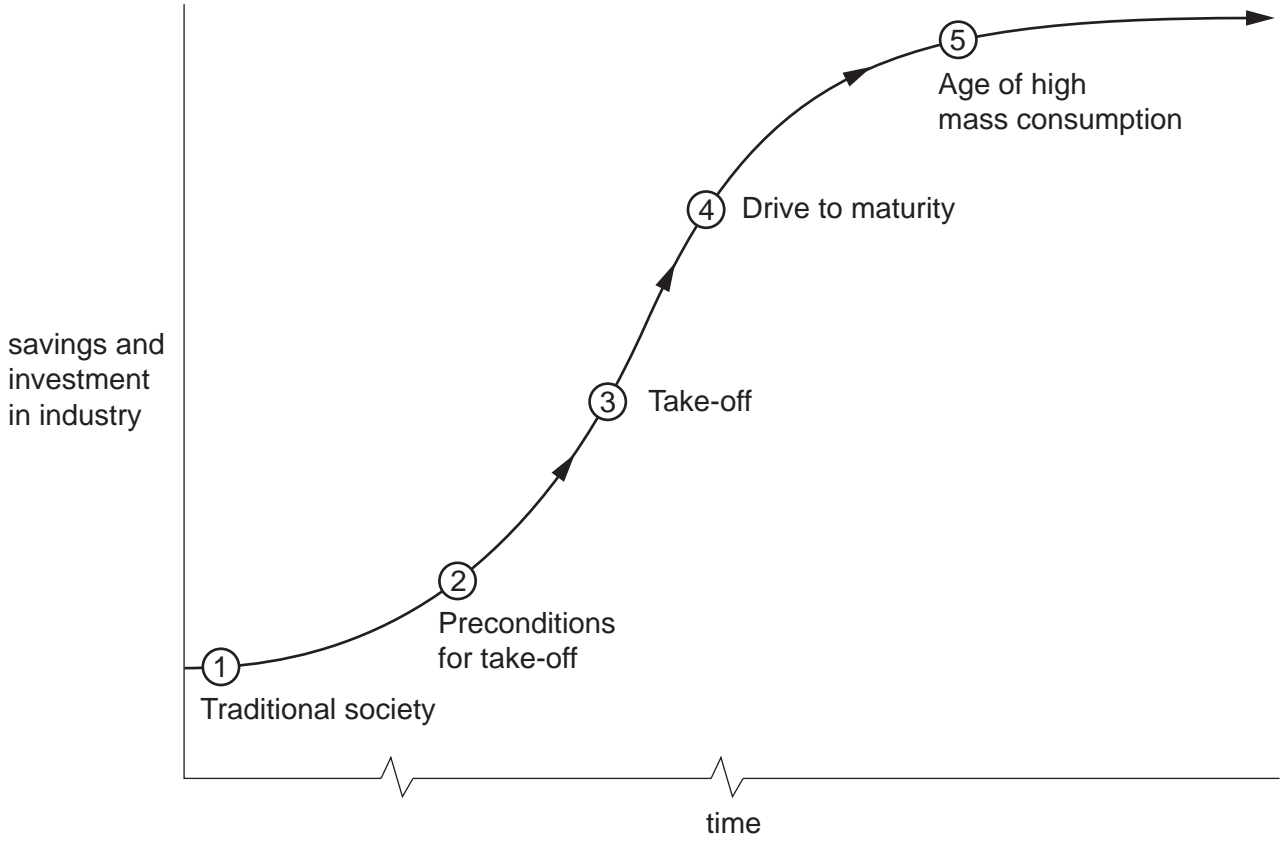

Fig. 3 for Question 7

Rostow's model of economic growth

Permission to reproduce items where third-party owned material protected by copyright is included has been sought and cleared where possible. Every reasonable effort has been made by the publisher (UCLES) to trace copyright holders, but if any items requiring clearance have unwittingly been included, the publisher will be pleased to make amends at the earliest possible opportunity.

University of Cambridge International Examinations is part of he Cambridge Assessment Group. Cambridge Assessment is the brand name of University of Cambridge Local Examinations Syndicate (UCLES), which is itself a department of the University of Cambridge.

© UCLES 2009